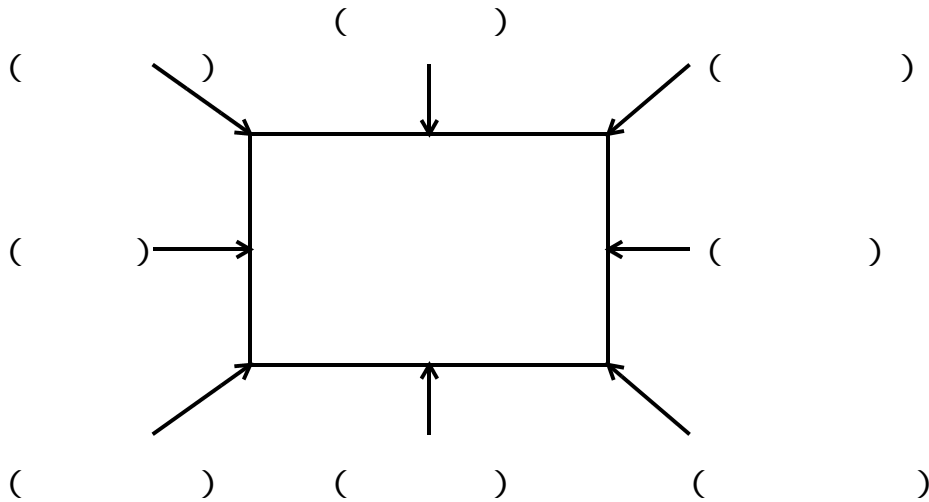
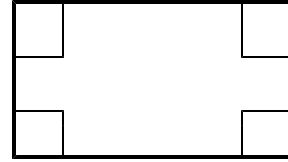


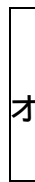

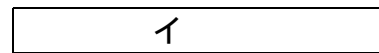


長方形のきまりを見つけよう

3年()組()番()

かどがみんな直角になっている
四角形を()といいます



長方形の辺の長さを調べましょう。



2つに切ると、どんな形ができるか調べましょう。

